WJEC CBAC

Name:

Units of measurement

AC 1.1

What units would you use to measure the following?

Object	Measure	Unit
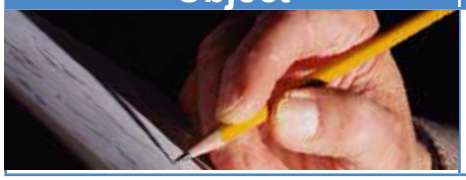	Length of a pencil	
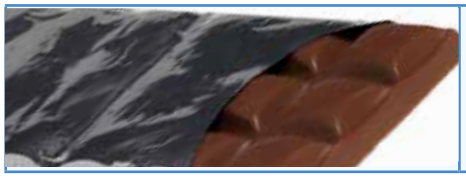	Weight of a chocolate bar	
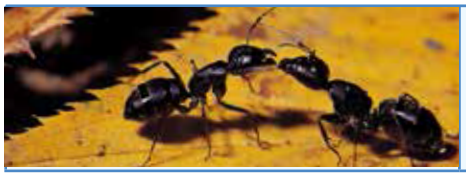	Length of an ant	
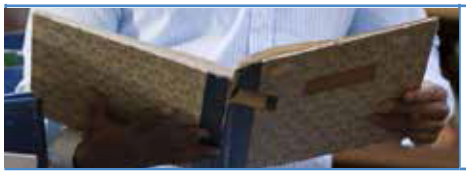	Width of a book	
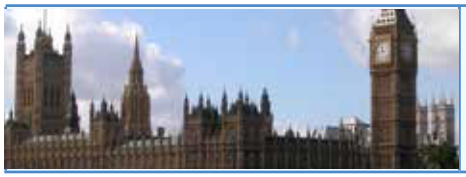	Height of Big Ben	
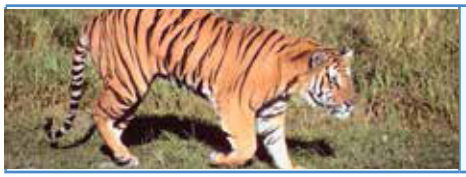	Weight of a tiger	
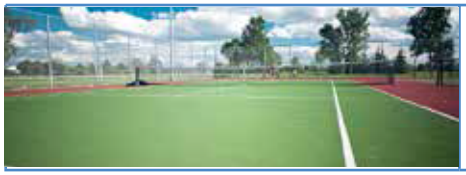	Length of a tennis court	
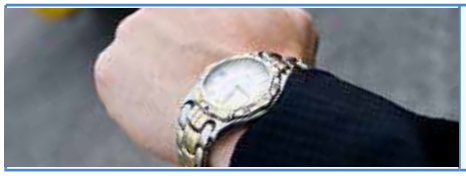	Weight of a watch	